CORE
Metadata, citation and similar papers at core.ac.uk
Provided by HKU Scholars Hub
The HKU Scholars Hub The University of Hong Kong 香港大學學術庫

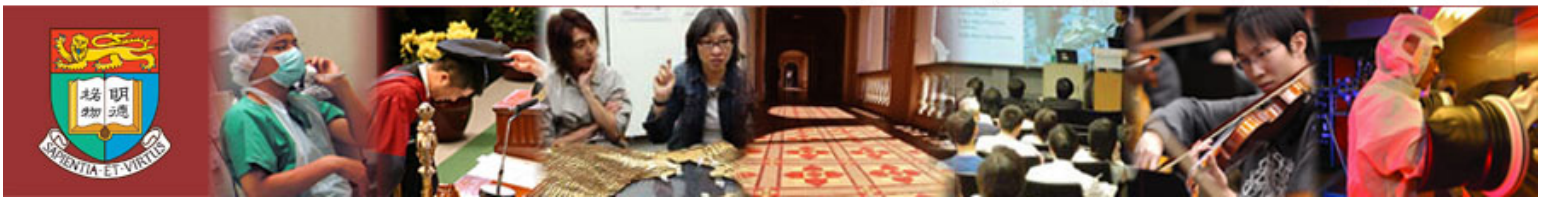

| Title | ECG Round: Cardiac arrest |
| --- | --- |
| Author(s) | Chan, WK; Lau, CP |
| Citation | Hong Kong Practitioner, 1999, v. 21 n. 12, p. 587-588 |
| Issued Date | 1999 |
| URL | http://hdl.handle.net/10722/45080 |
| Rights | Creative Commons: Attribution 3.0 Hong Kong License |

# Cardiac arrest

W K Chan 陳偉光, C P Lau 劉柱柏

## Clinical history:

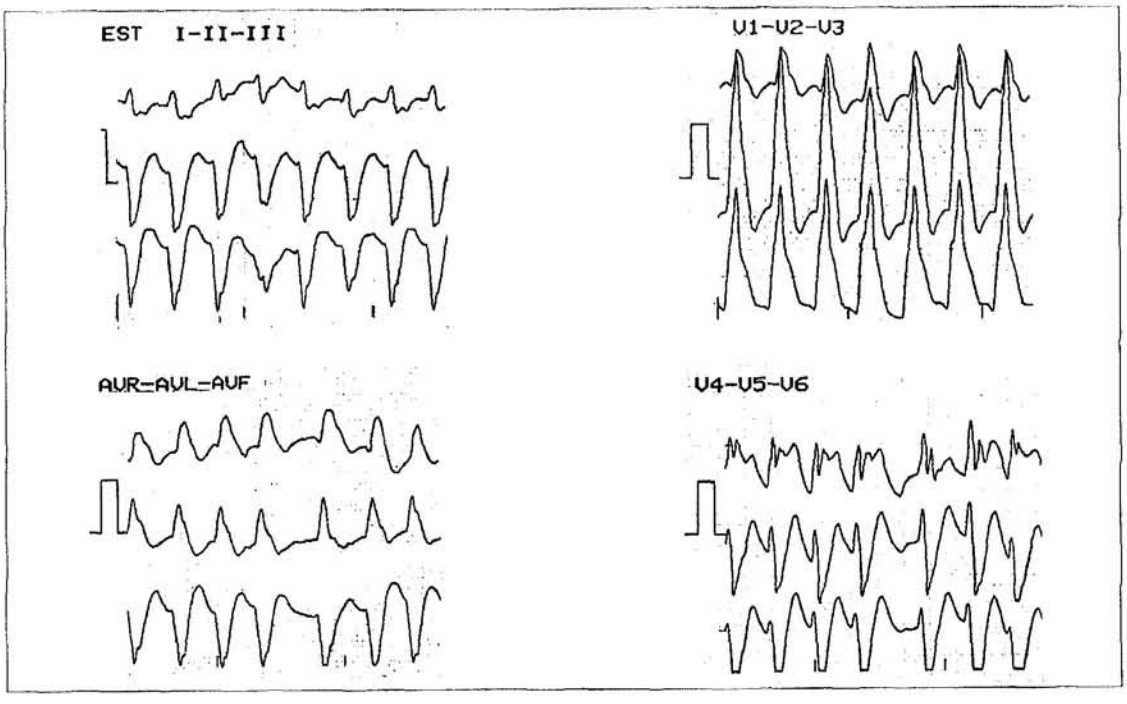

**Figure 1**

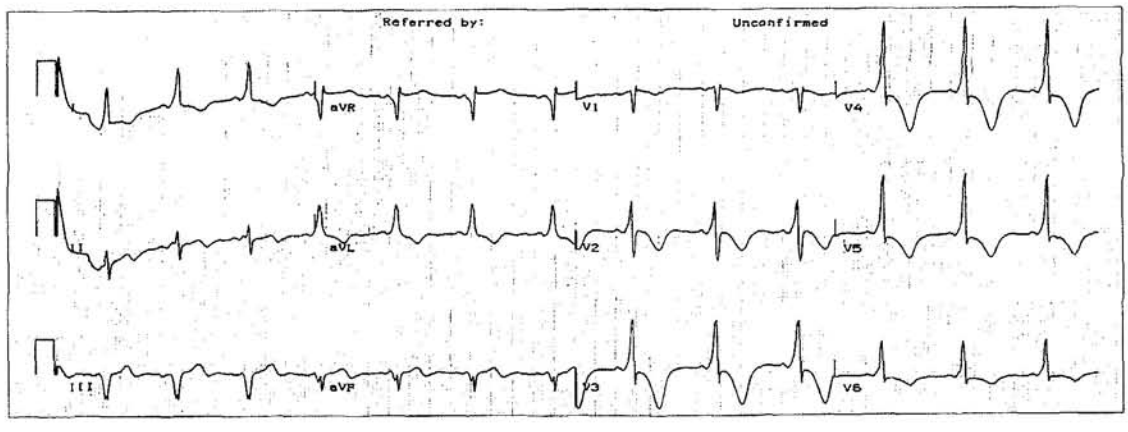

**Figure 2**

This 42-year-old gentleman with good past health presented to the Emergency Department with cardiac arrest. Cardiac monitor showed ventricular fibrillation. He was resuscitated and a 12 lead ECG was obtained (**Figure 1**). His cardiac rhythm became stable later and another 12 lead ECG was obtained (**Figure 2**).

*See page 590 for the answers*

# ECG Round

## Question 1:

**What was the cardiac rhythm shown in Figure 1?**

A. Sinus tachycardia

B. Ventricular tachycardia

C. Atrial fibrillation with aberrant conduction

D. Preexcited atrial fibrillation (atrial fibrillation complicating Wolff-Parkinson-White Syndrome)

## Question 2:

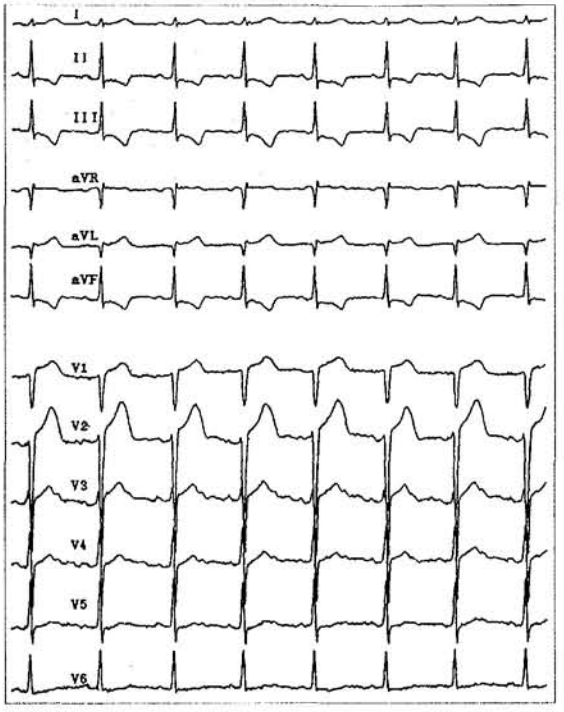

**Figure 3**

**In view of the life-threatening nature of his arrhythmia, he underwent an interventional cardiological procedure under local anaesthesia. Figure 3 shows the ECG after that procedure. What was the procedure?**

A. Radiofrequency ablation of the accessory pathway

B. Direct current ablation of the atrioventricular node

C. Surgical division of the accessory pathway

D. Coronary artery bypass grafting